AZAAN INTERNATIONAL SCHOOL

Grade - I **Activity Sheet- XIII** **Subject-E.V.S**

Name: _____**Class:** _____ **Sec:** _____

LESSON NO:13.WAYS I TRAVEL.

I. Fill in the blanks with the correct options given in the brackets.

1. The _____ is used to carry sick people to the hospital in case of emergency. (Scooter / Ambulance)
2. The _____ is used by fireman to travel to the places where fire needs to be put off. (Bus / Fire engine)
3. _____ makes a lot of noise. (Cycle / Car)
4. Tongas and bullock carts are moved by _____. (animals/ engines)
5. The most important part of a vehicle is an _____. (Wings /Engine)

II.

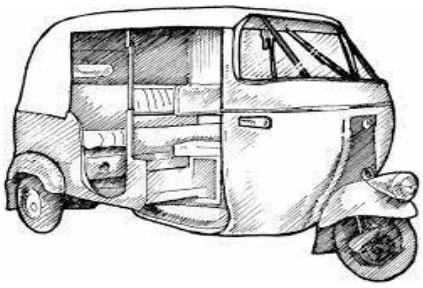

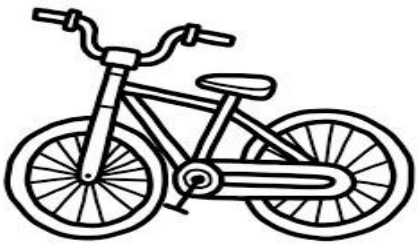

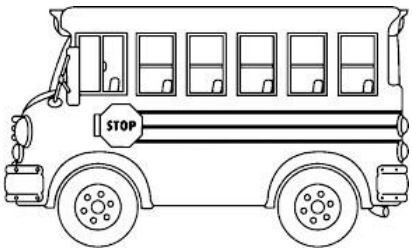

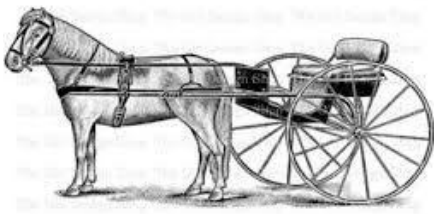

Circle the vehicles which do not give out smoke.

III. Draw a vehicle that we use in air/water.

IV.

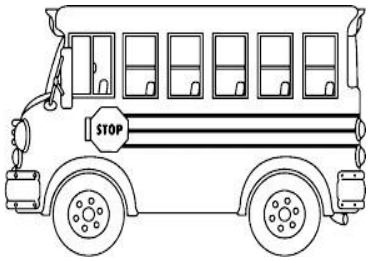

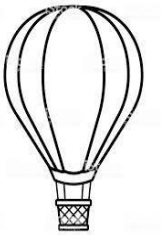

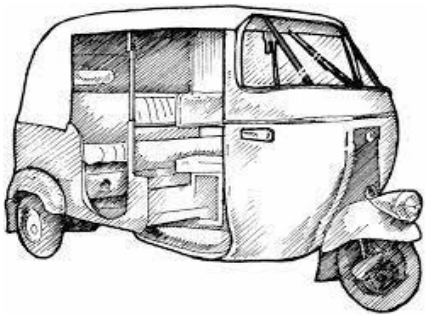

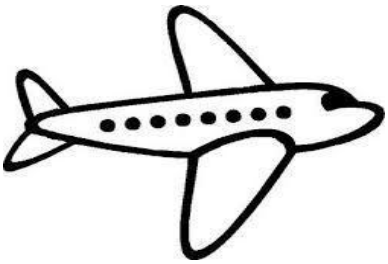

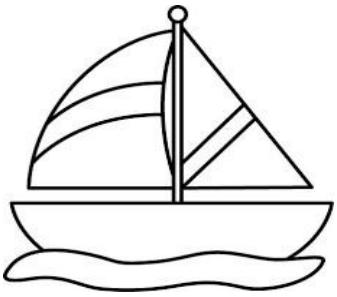

Identify the mode of transport and write 'A' for Air transport, 'W' for water transport and 'L' for Land transport.

AZAAN INTERNATIONAL SCHOOL

Grade - I **Activity Sheet- XIV** **Subject-E.V.S**

Name: _____**Class:** _____ **Sec:** _____

LESSON NO:14.THE EARLIEST PEOPLE.

I. Name the following.

1. Early humans lived in - C ____ ____ E
2. Early humans wore dresses made of - L E ____ V ____ S
3. Early humans ate food - _____ A W
4. Early humans made fire with - S ____ O ____ ____ S
5. Wheels were used to make - P ___ T ___

II. Match the following.

1. Place where early humans lived

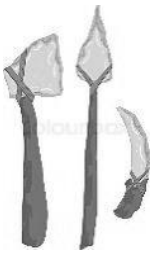

2. Used to make fire

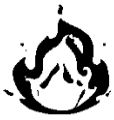

3. Tools used for hunting

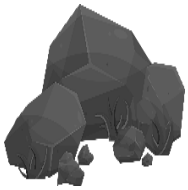

4. Use to protect humans from wild animals

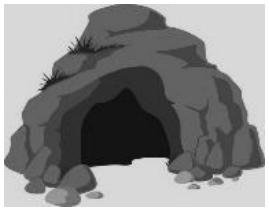

III. Choose the correct answer for the following.

1. Early humans lived on __. ( )

a. trees b. houses

2. Early humans moved from one place to another in search of __ . ( )

a. Food b. cloths

3. They used tools made out of __. ( )

a. stones b . Metal

4. Early humans used fire for ___. ( )

a . Cooking b. finding food

IV.

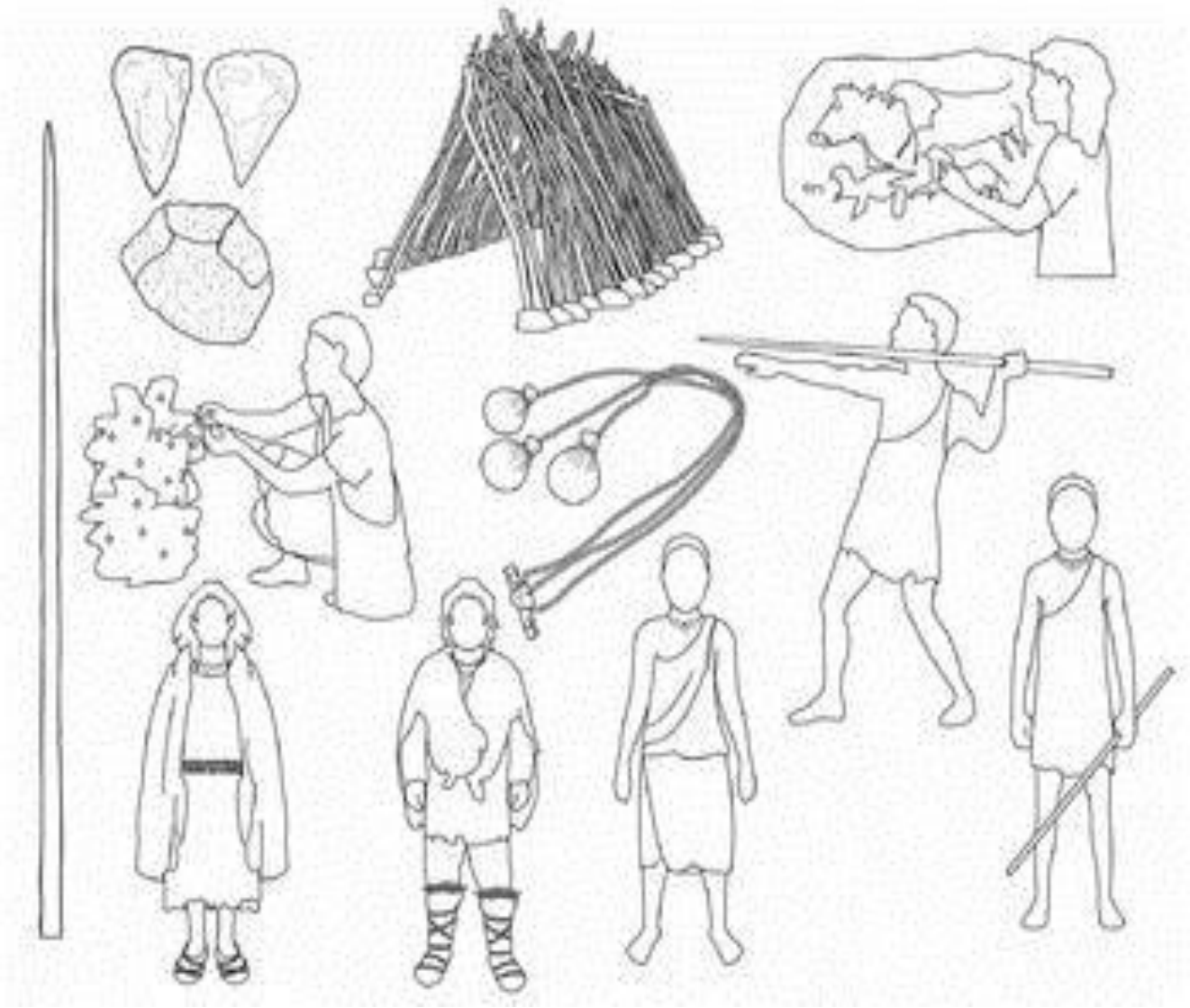

Colour the following picture of early human.